Count one less to 20

Thursday 21st January

Flashback 4

Year 1 | Week 6 | Day 4

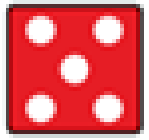

1) $\square = 1 + 9$

2) Work out $8 + 0$

3)

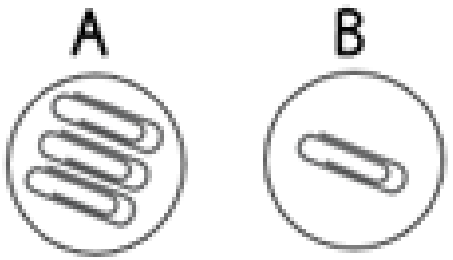

Use more or fewer to complete the sentence.

Group B has _____ than group A.

4)

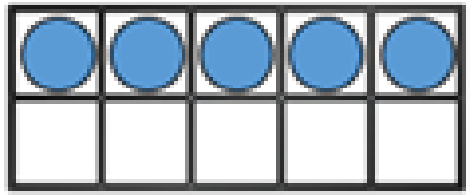

What number is shown?

White Rose Maths

One less

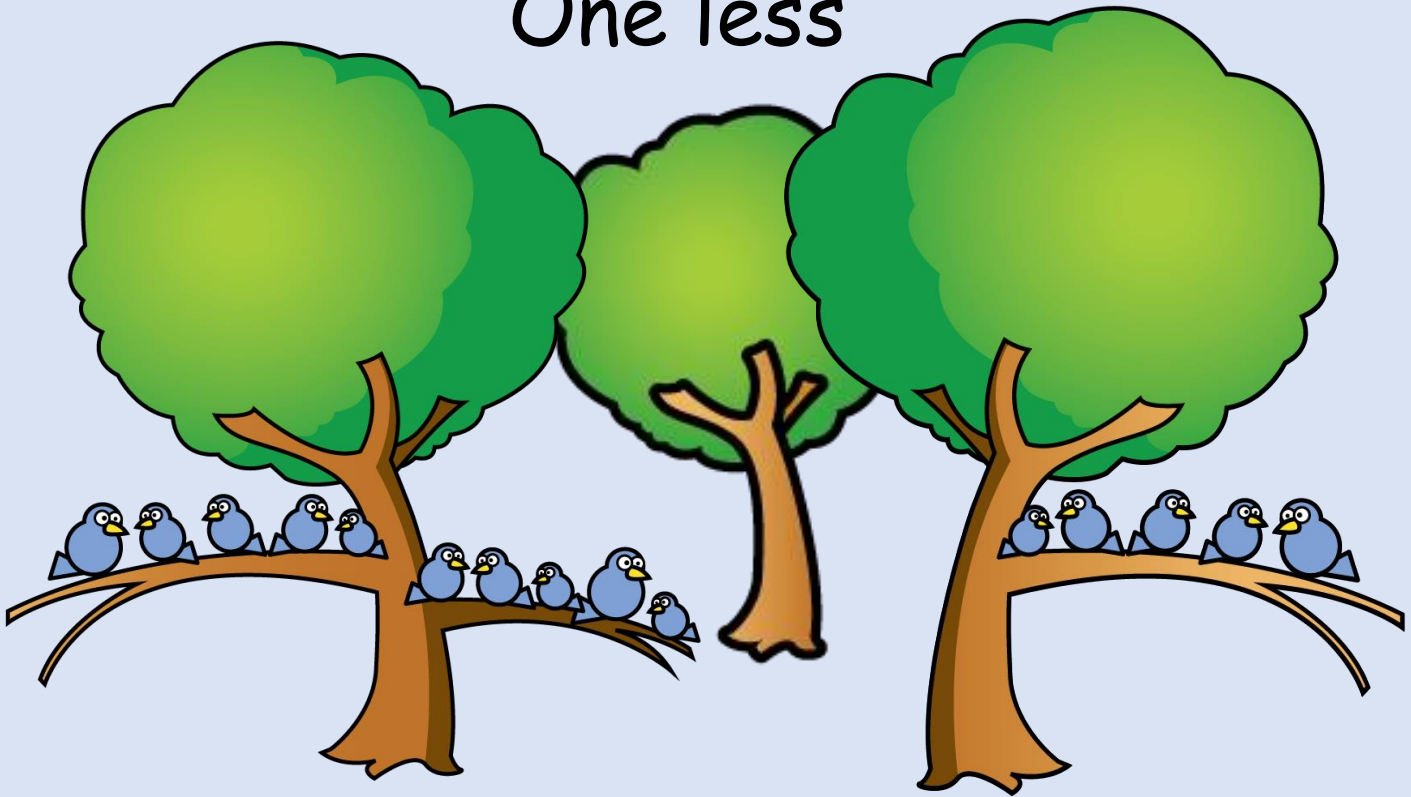

Rosie counted 15 birds this morning.
An hour later she counted one less.
How many birds are there now?

One less than 15 is 14

Have a think

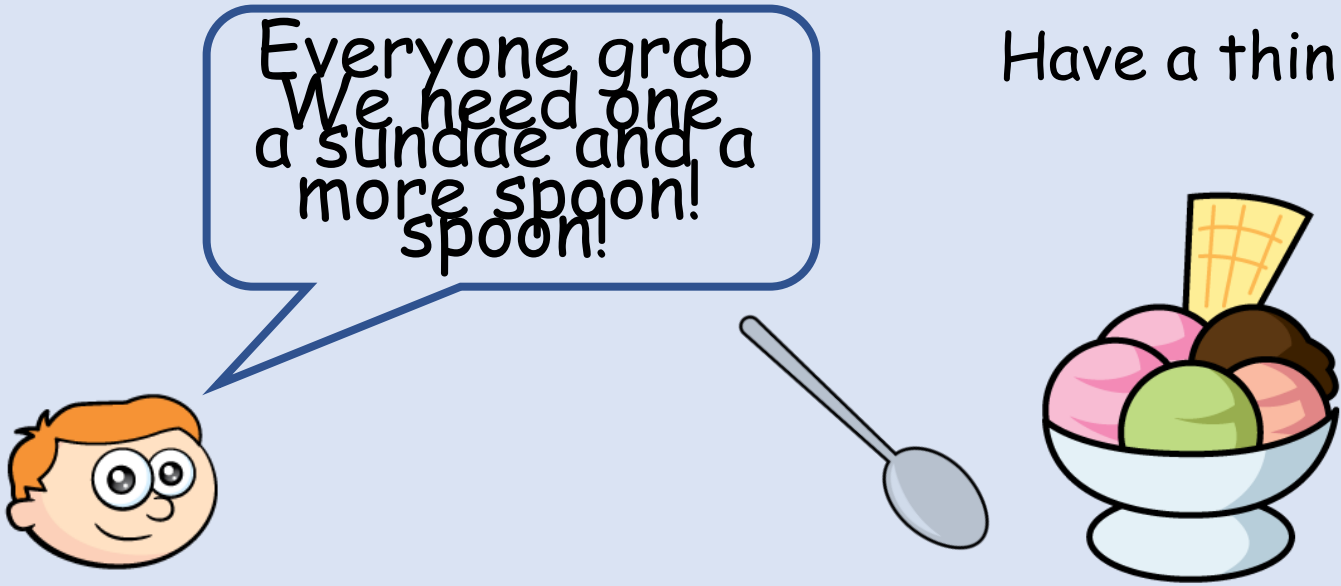

There are 13 sundaes.

How many spoons were there?

One less than 13 is 12

11	12	13	14	15	16	17	18	19	20

One <u>less</u> than 14

11	12	13	14	15	16	17	18	19	20

One <u>less</u> than 16

11	12	13	14	15	16	17	18	19	20

One <u>less</u> than 12

11	12	13	14	15	16	17	18	19	20

One <u>less</u> than 16

11	12	13	14	15	16	17	18	19	20

One <u>less</u> than 20

11	12	13	14	15	16	17	18	19	20

One <u>less</u> than 14

Can you find one <u>less</u> than 14?

Can you find one <u>less</u> than 19?

Can you find one <u>less</u> than 15?

Can you find one <u>less</u> than 11?

11	12	13	14	15	16	17	18	19	20

Use the number track to help you find one less than....

18 One less → 17 One less → 16

11	12	13	14	15	16	17	18	19	20

Use the number track to help you find one less than....

13 One less → 12 One less → 11

11	12	13	14	15	16	17	18	19	20

Have a think

Can you think of 2 ways to describe this number?

11	12	13	14	15	16	17	18	19	20

12 is one more than 11

12 is one less than 13

Please complete worksheet.

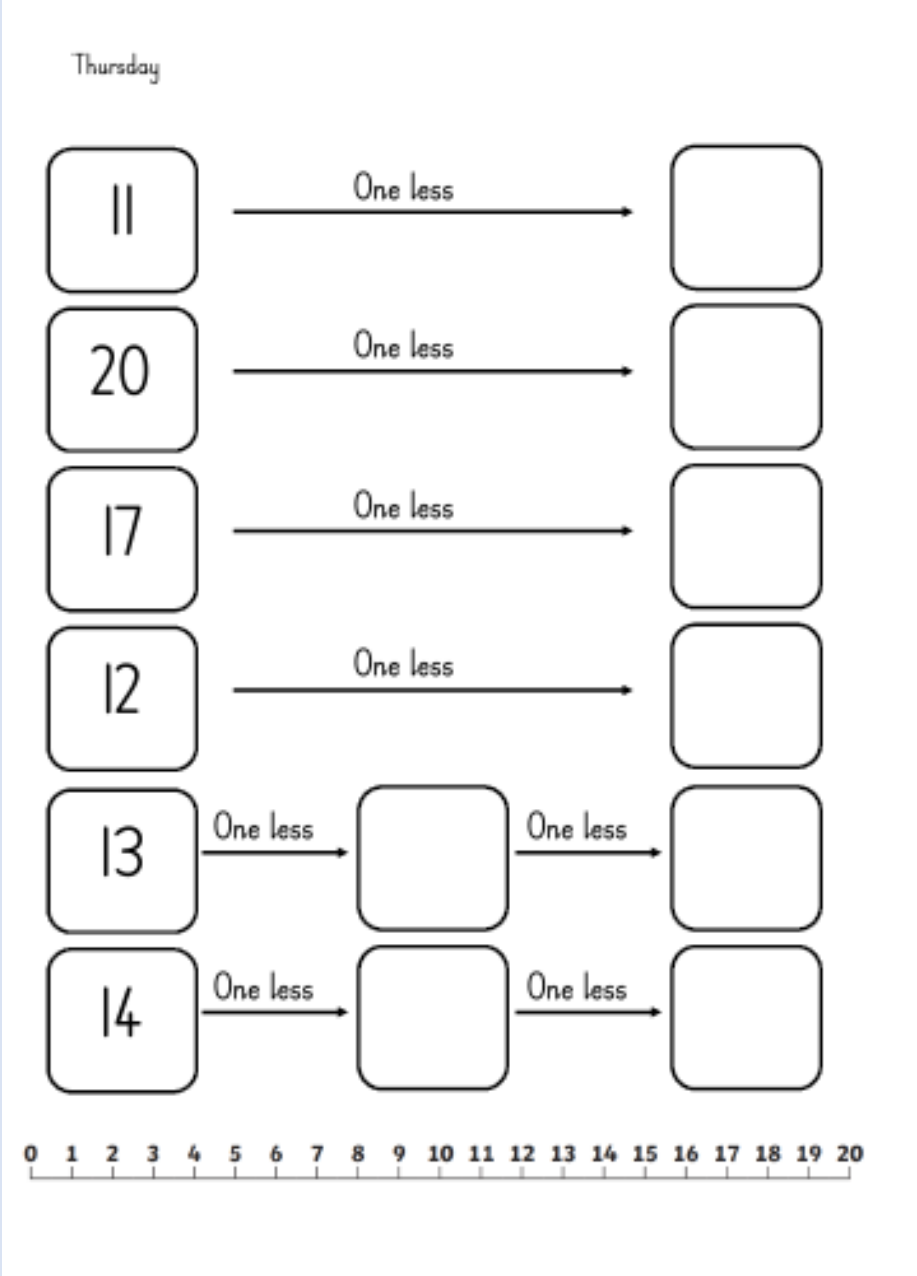

Thursday

11	One less →			
20	One less →			
17	One less →			
12	One less →			
13	One less →		One less →	
14	One less →		One less →	

0 1 2 3 4 5 6 7 8 9 10 11 12 13 14 15 16 17 18 19 20