Tuesday 19th January 2021

Flashback 4

Year 1 | Week 6 | Day 2

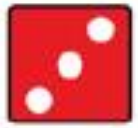

1) $3 + \square = 5$

2)

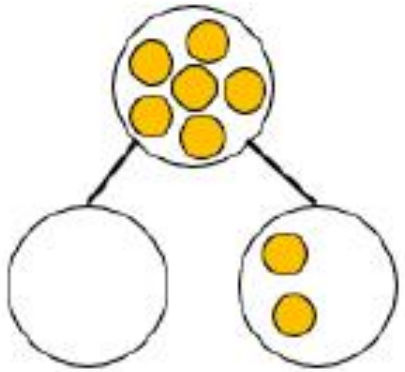

Draw the missing part.

3) What is one less than 2?

4) One more than 9 is ____

White Rose Maths

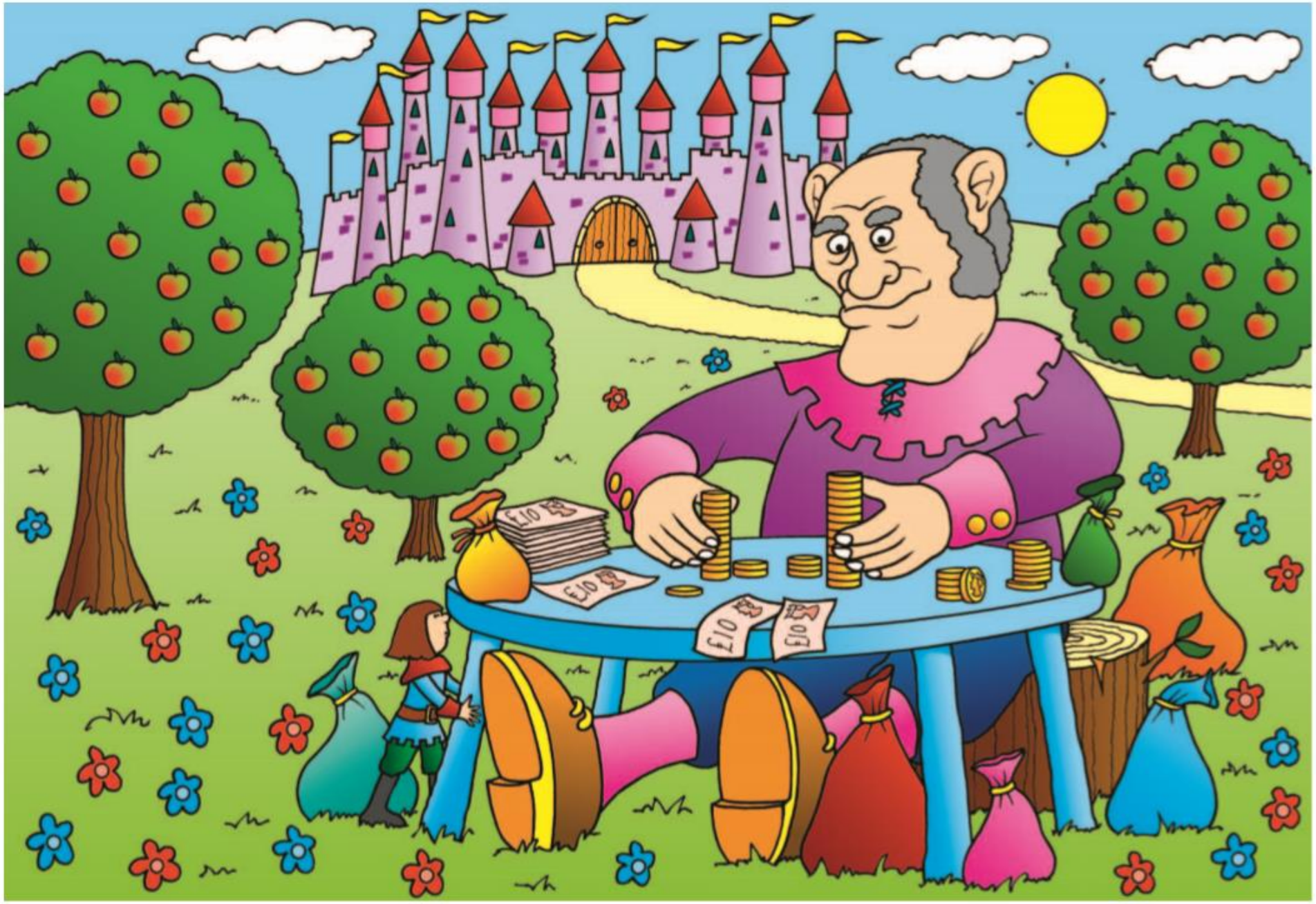

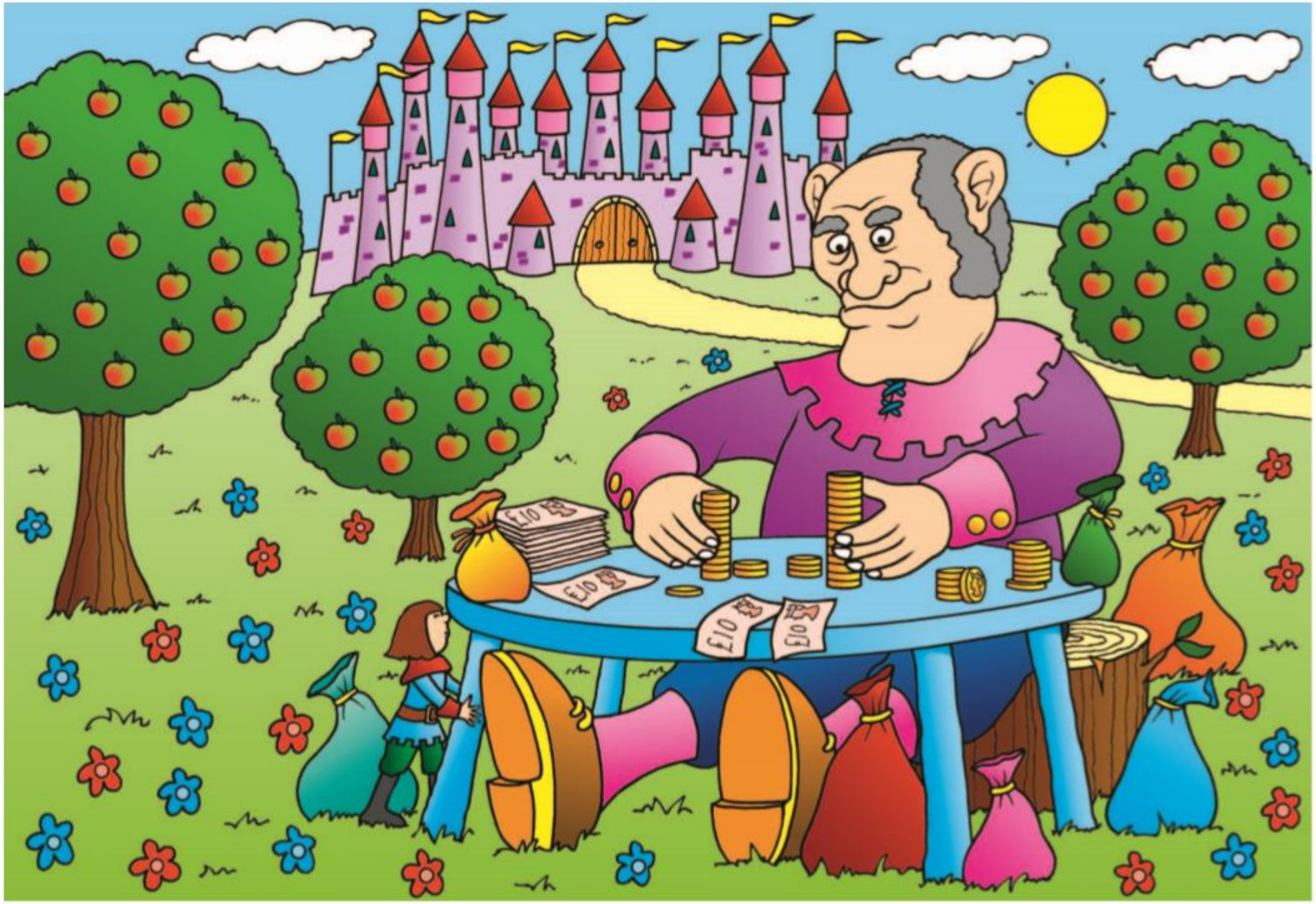

What can you see?

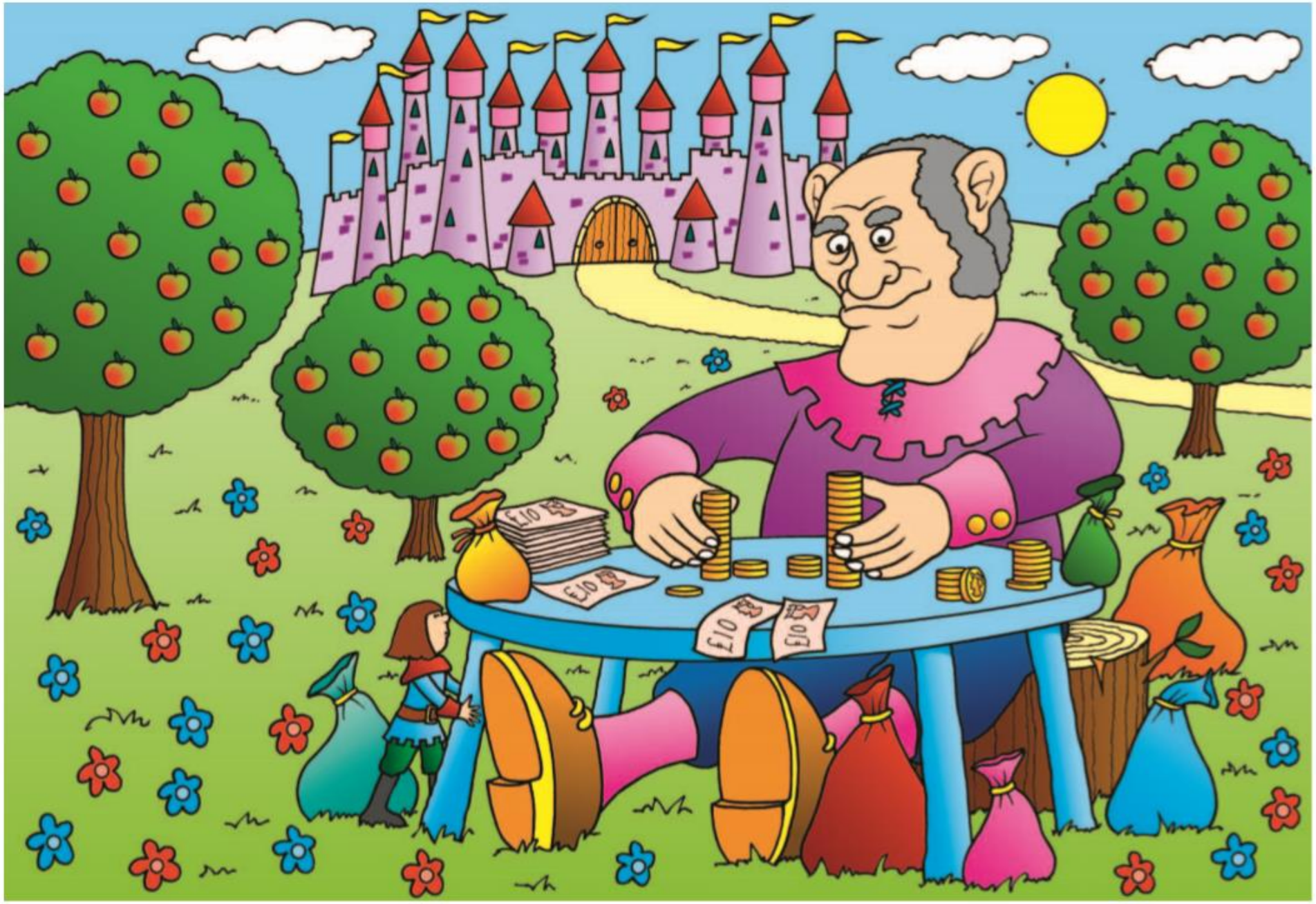

How many apples?

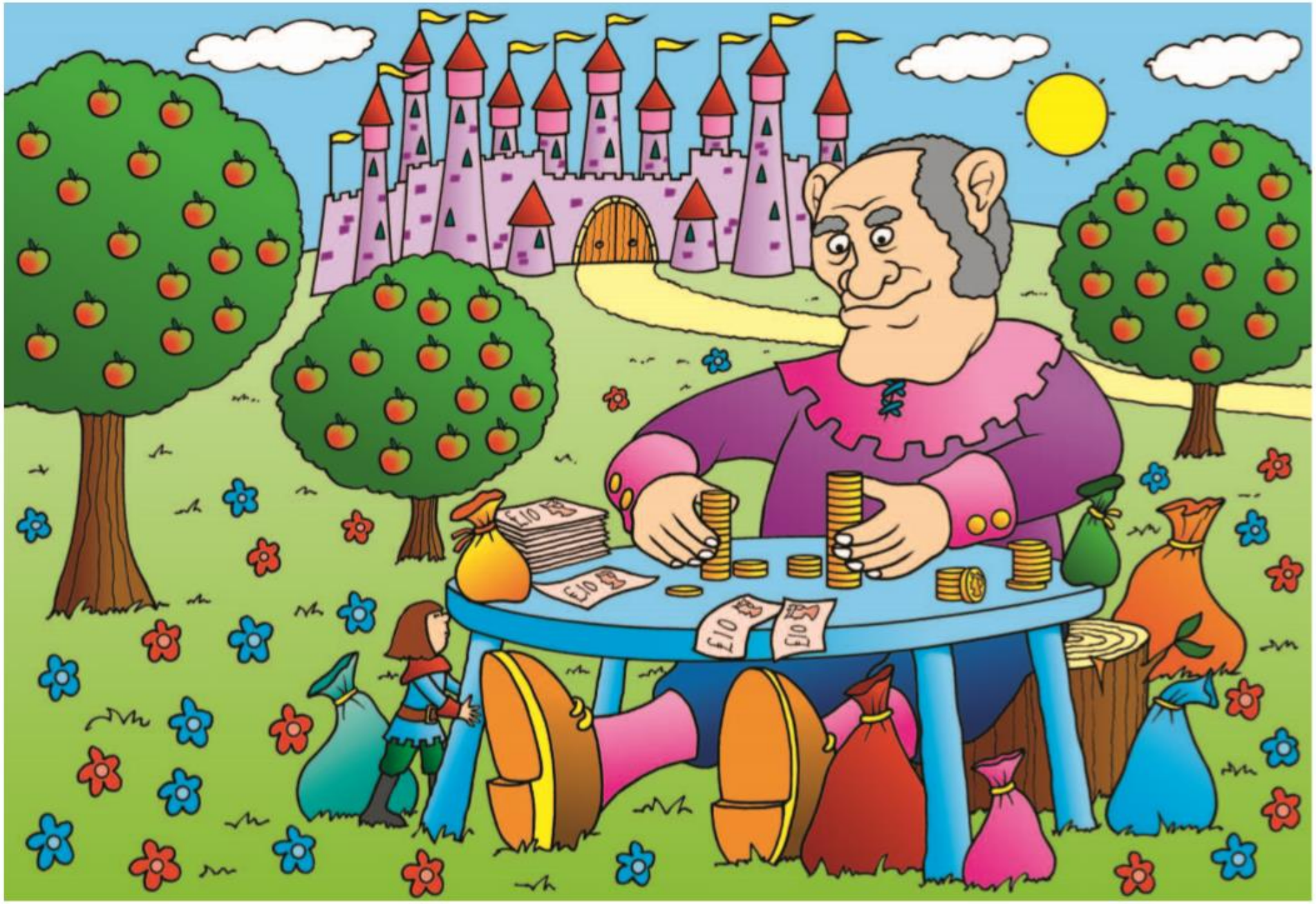

Which tree has the most apples?

How many blue flowers?

Count to 20

https://www.youtube.com/watch?v=D0Ajq682yrA

Can we now count backwards from 20?

https://www.youtube.com/watch?v=fS60rraBhz4

Re-read story

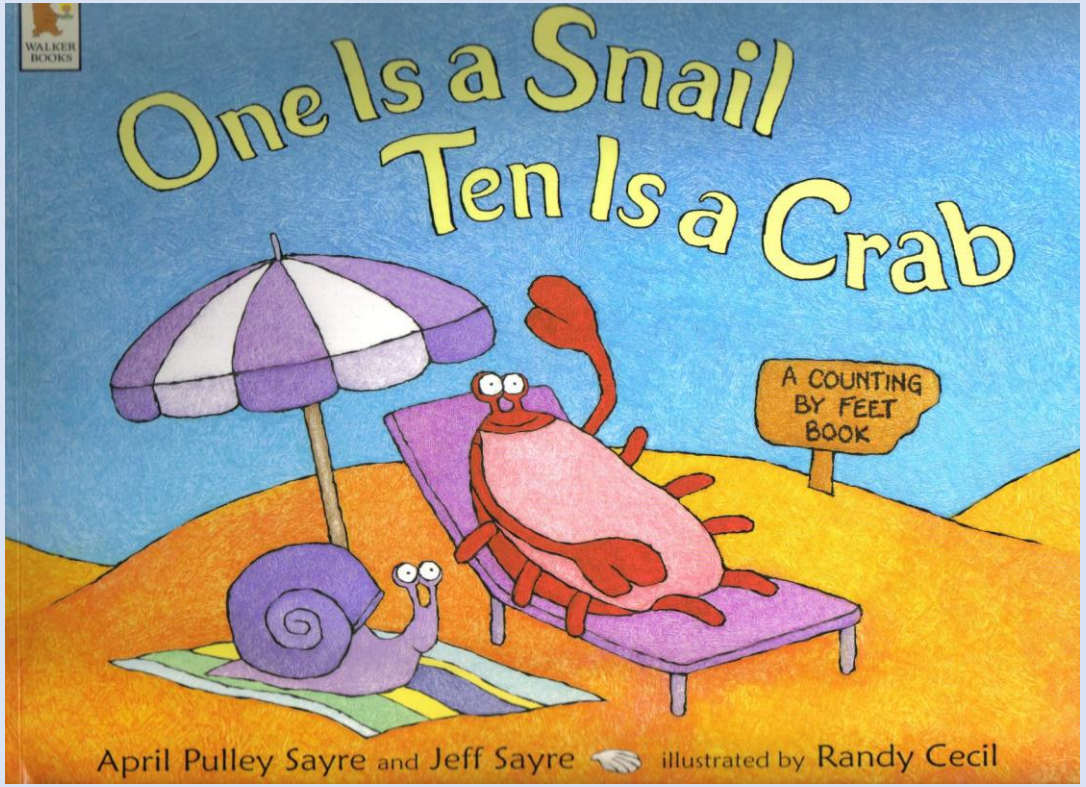

https://www.youtube.com/watch?v=mv5DADiIcGg

How many ways can you make 18?

Tuesday 19th January 2021

How many ways can you make 18?

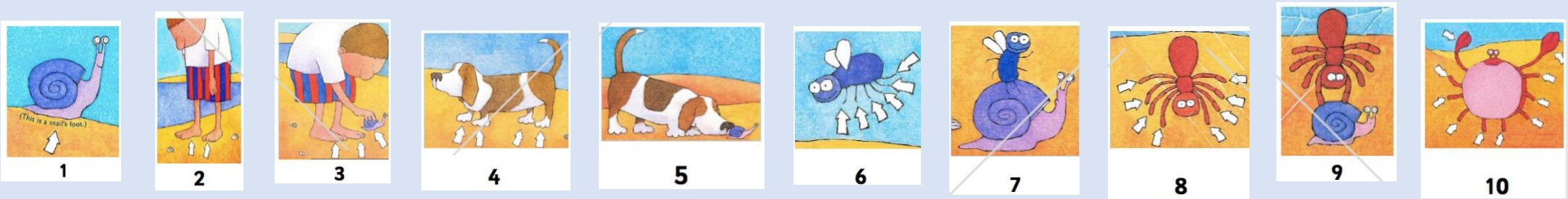

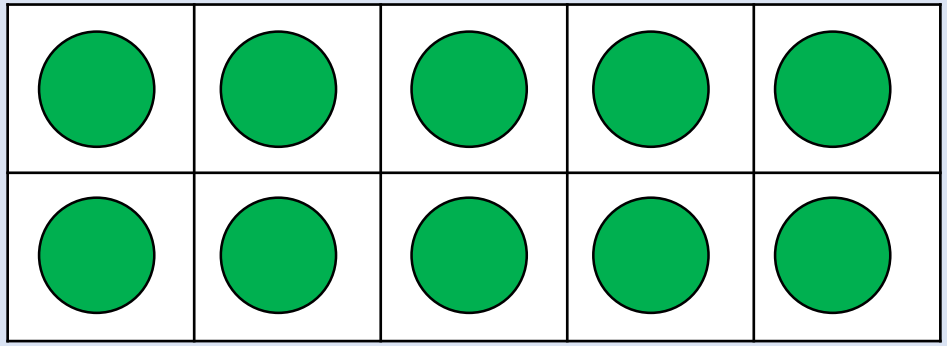

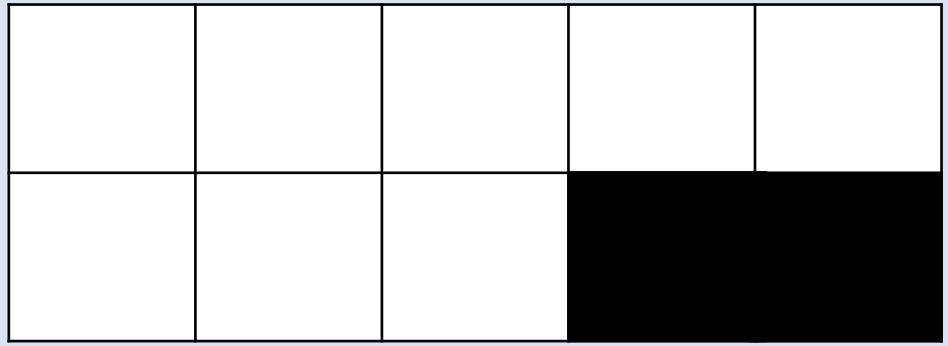

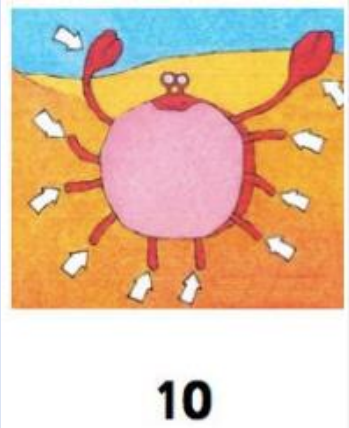

Use the animals to make 18. Can you use more than 2 animals?
How many ways can you make 18?

Super Challenge!
How many ways can you make 18?

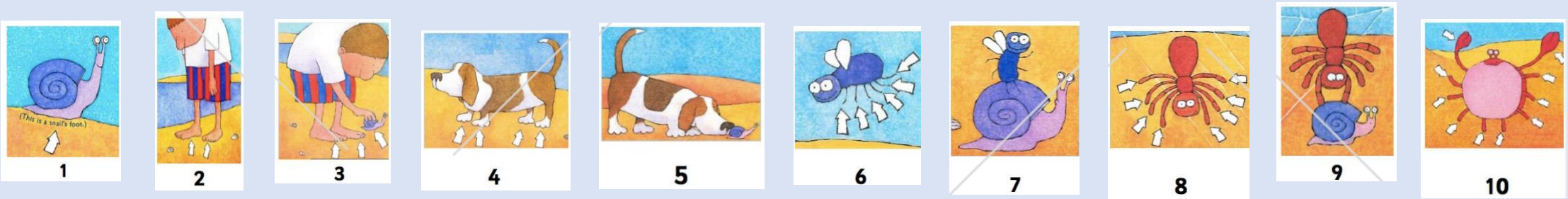

Use the animals to make 18. How many ways can you find? What is the least amount of animals? What is the most?