Year 2

Money

Answers

1 Count the money.

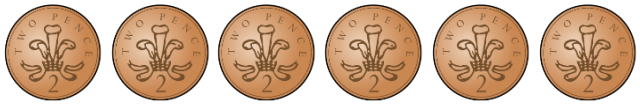

12 p

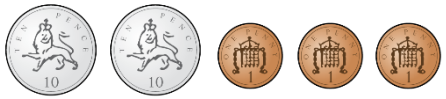

23 p

1 mark

1 mark

2 Mo has this coin.

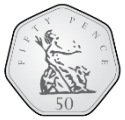

Alex has these coins.

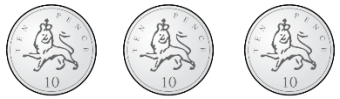

Who has the most money?

Mo

1 mark

3

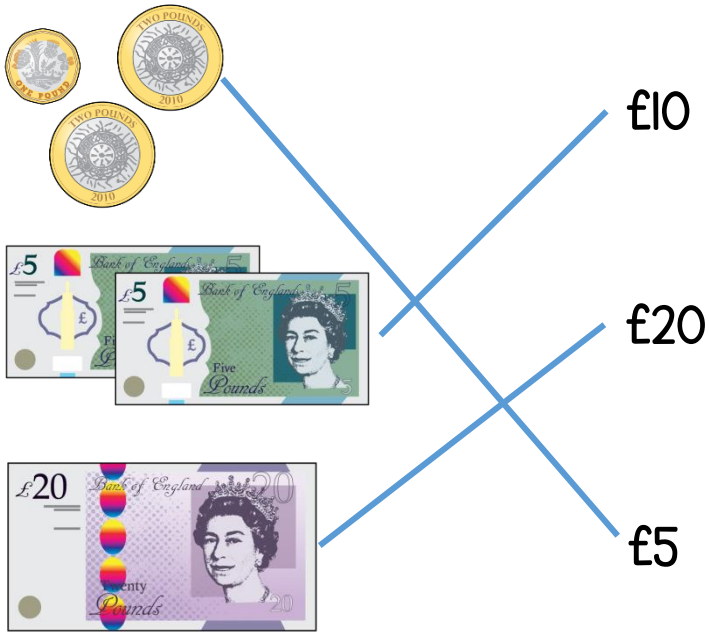

Match the money to the correct amount.

1 mark

4

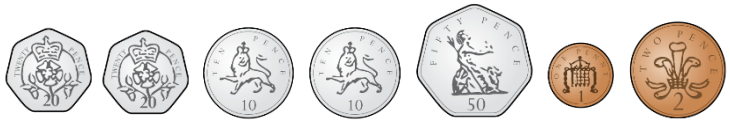

Tick coins that make 61p

Accept either
20 + 20 + 10 + 10 + 1
or 50 + 10 + 1

1 mark

5 A bag costs £35

A coat costs £62

How much more does the coat cost?

£ 27

1 mark

6

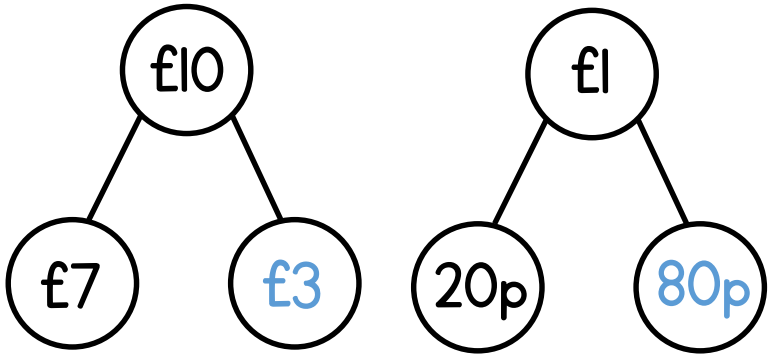

Complete the part-whole models.

2 marks

7

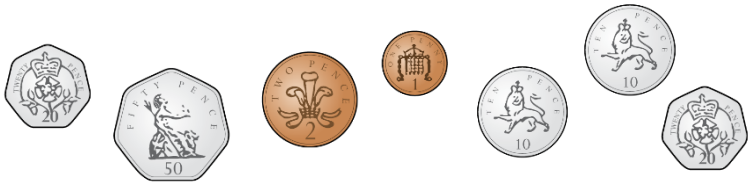

Eva has 80p.

Dora has 12p **more** than Eva.

Circle the coins Dora has.

Accept either
50 + 20 + 20 + 2 or
50 + 20 + 10 + 10 + 2

1 mark

8

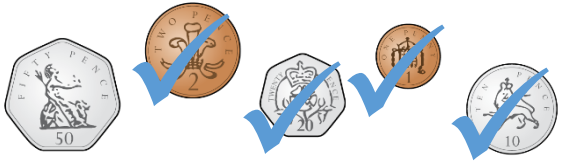

Amir has 4 different coins in his money box.

He has less than 60p altogether.

Tick 4 different coins which could be in his money box.

1 mark

9 Here is a café price list for sandwiches.

Cheese	32p
Egg	29p
Chicken	35p
Jam	33p

Tommy buys two sandwiches.

The total cost is 65p.

Which two sandwiches does he buy?

Cheese and Jam

1 mark

Rosie buys a jam sandwich.

She pays with a single coin.

She receives 17p change.

What coin did she use to pay?

50 p

1 mark

Circle how confident you feel with money.

1	2	3	4	5
Not confident				Very confident