Area Recap: What did we learn before half term?

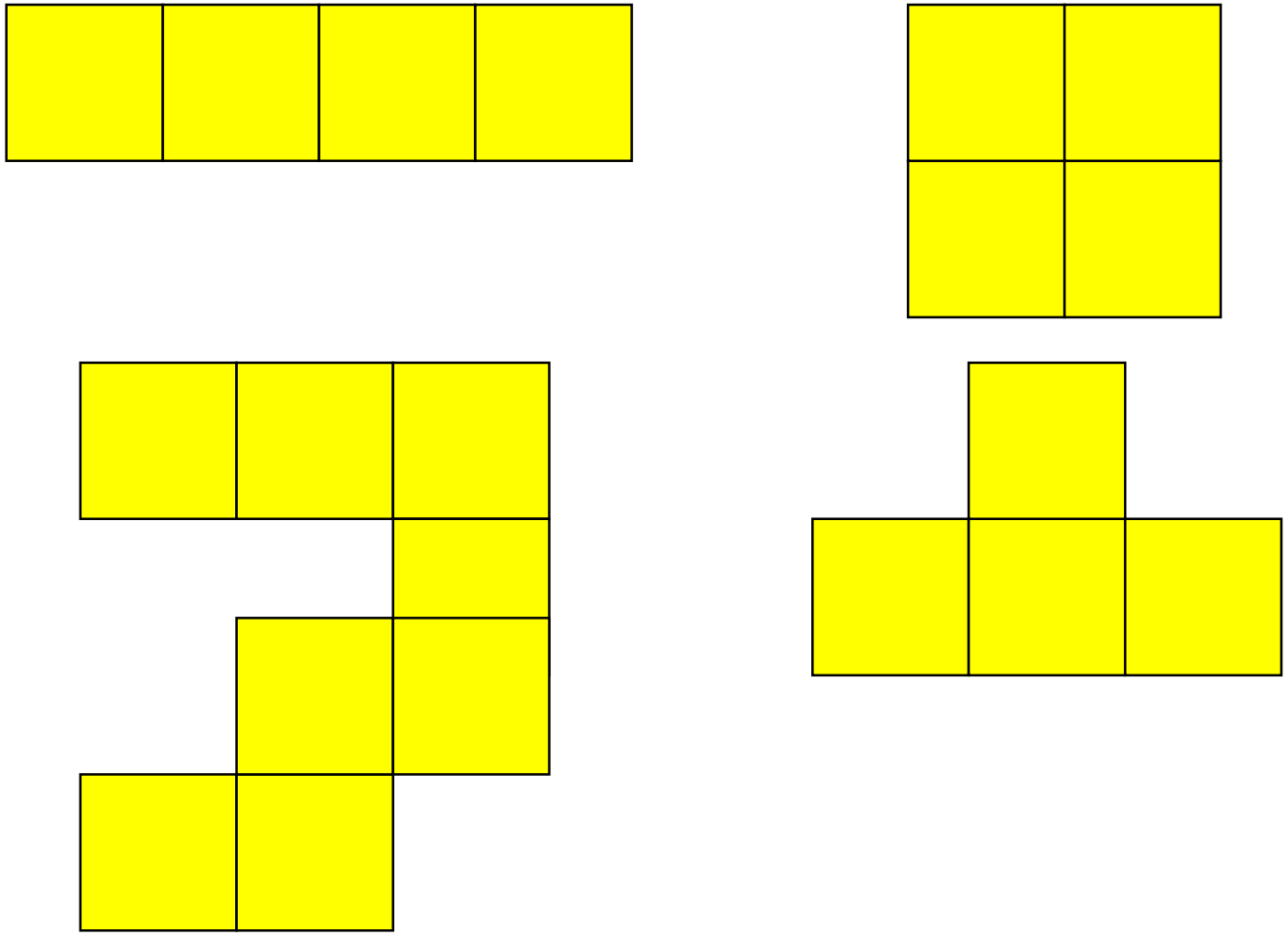

These shapes have the same area. 4 squares

What is area?

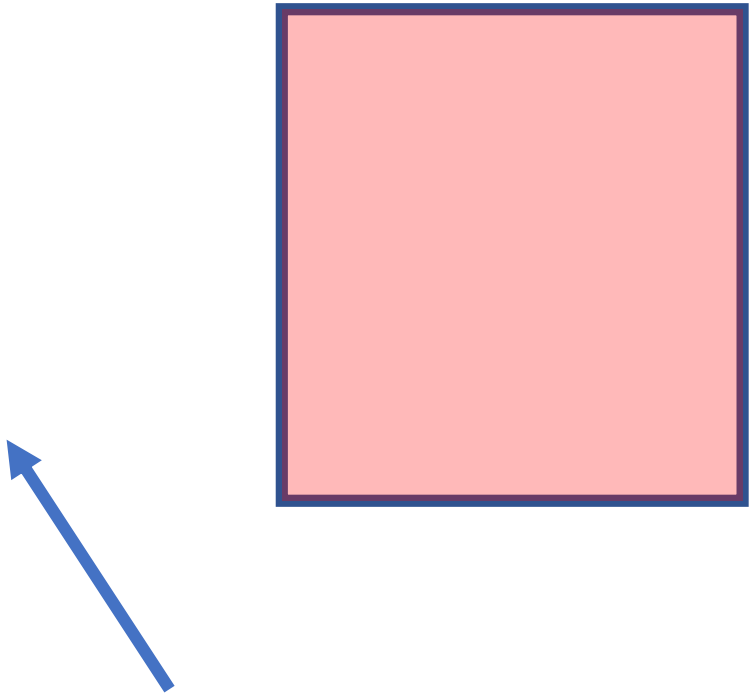

Area is the amount of space taken up by the 2D shape.

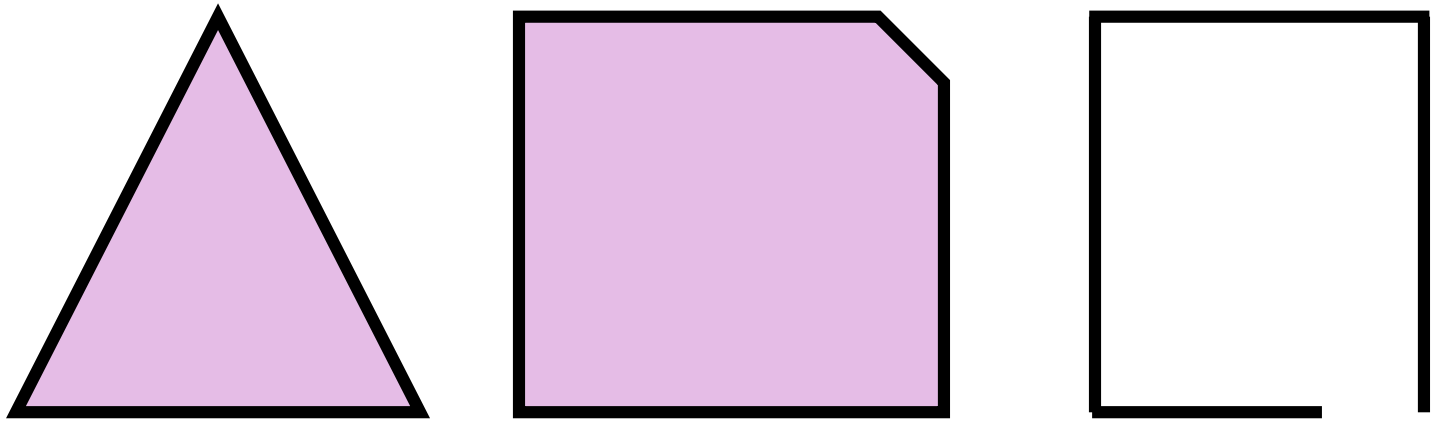

Can you visualise the areas of
these shapes?

Area is the space taken up by a 2D shape.

Area is the space taken up by a **closed** 2D shape.

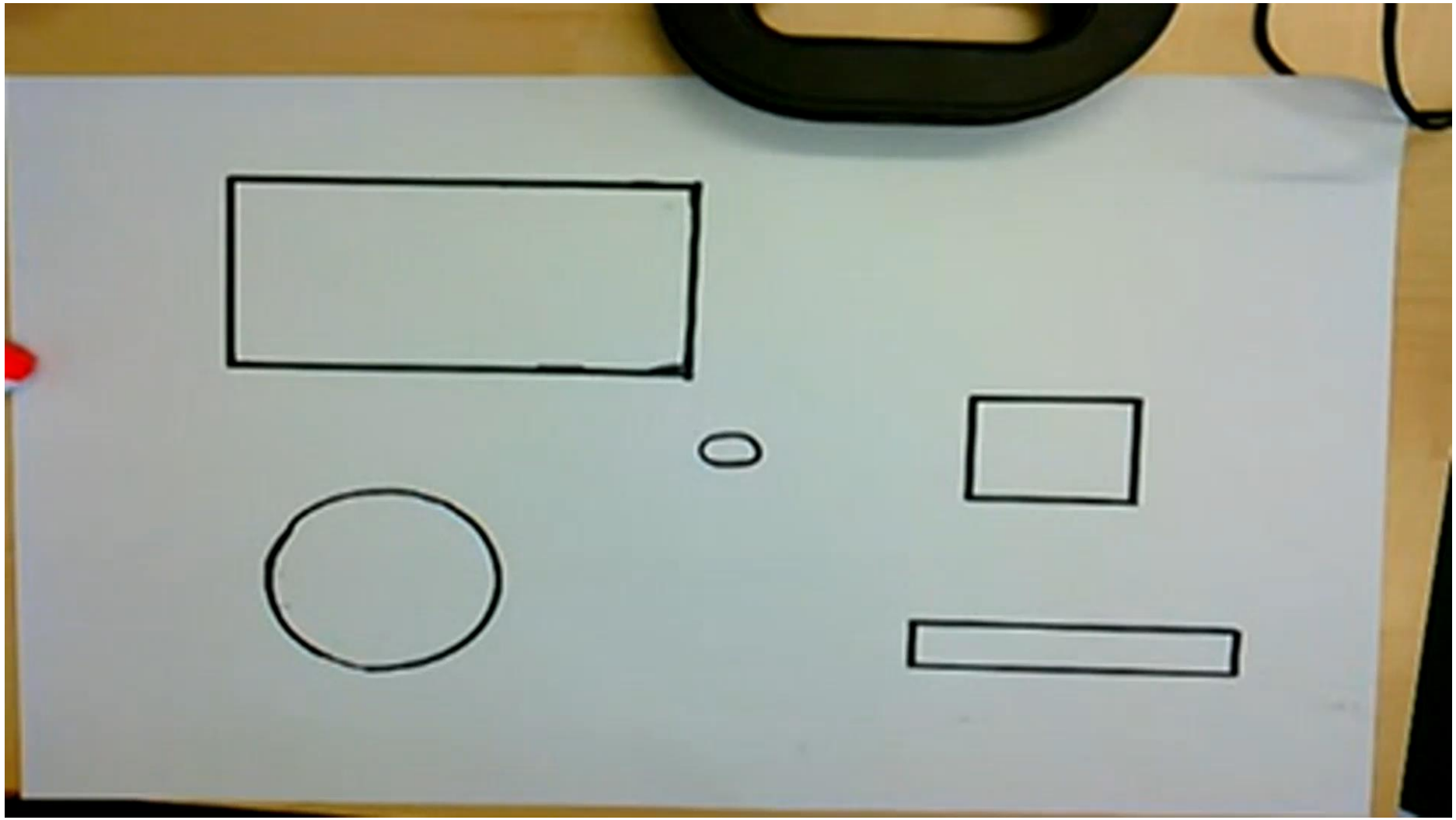

Top tip – make a mark in each square you have counted to save you counting it twice

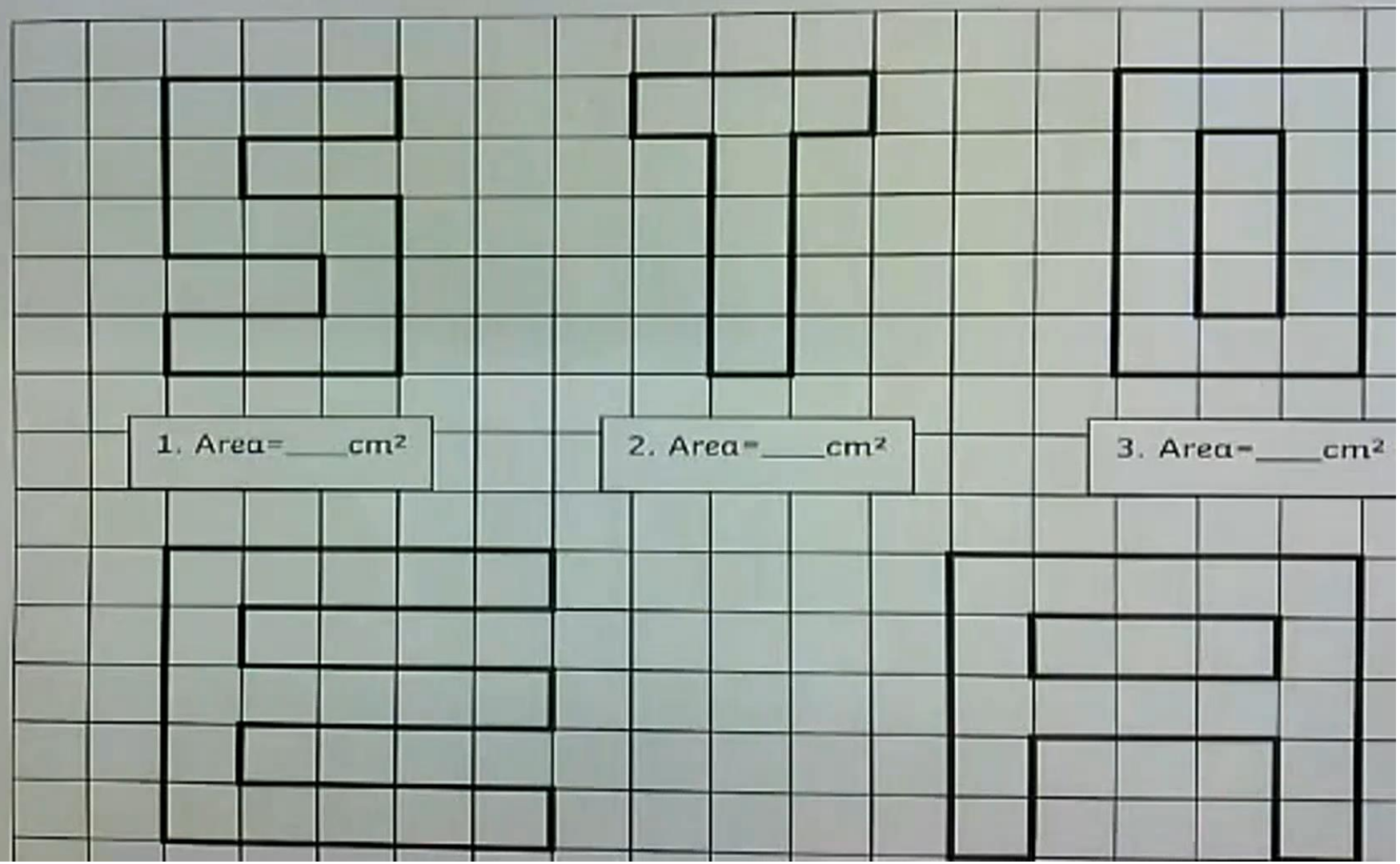