MAKING SHAPES

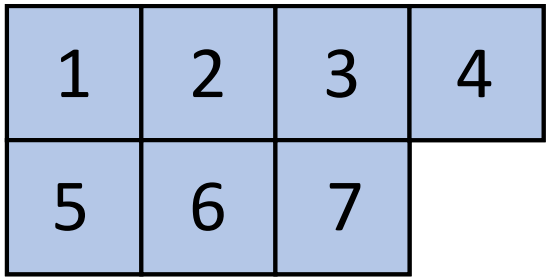

What is the area of this shape?

7 squares

Make another shape with the same area.

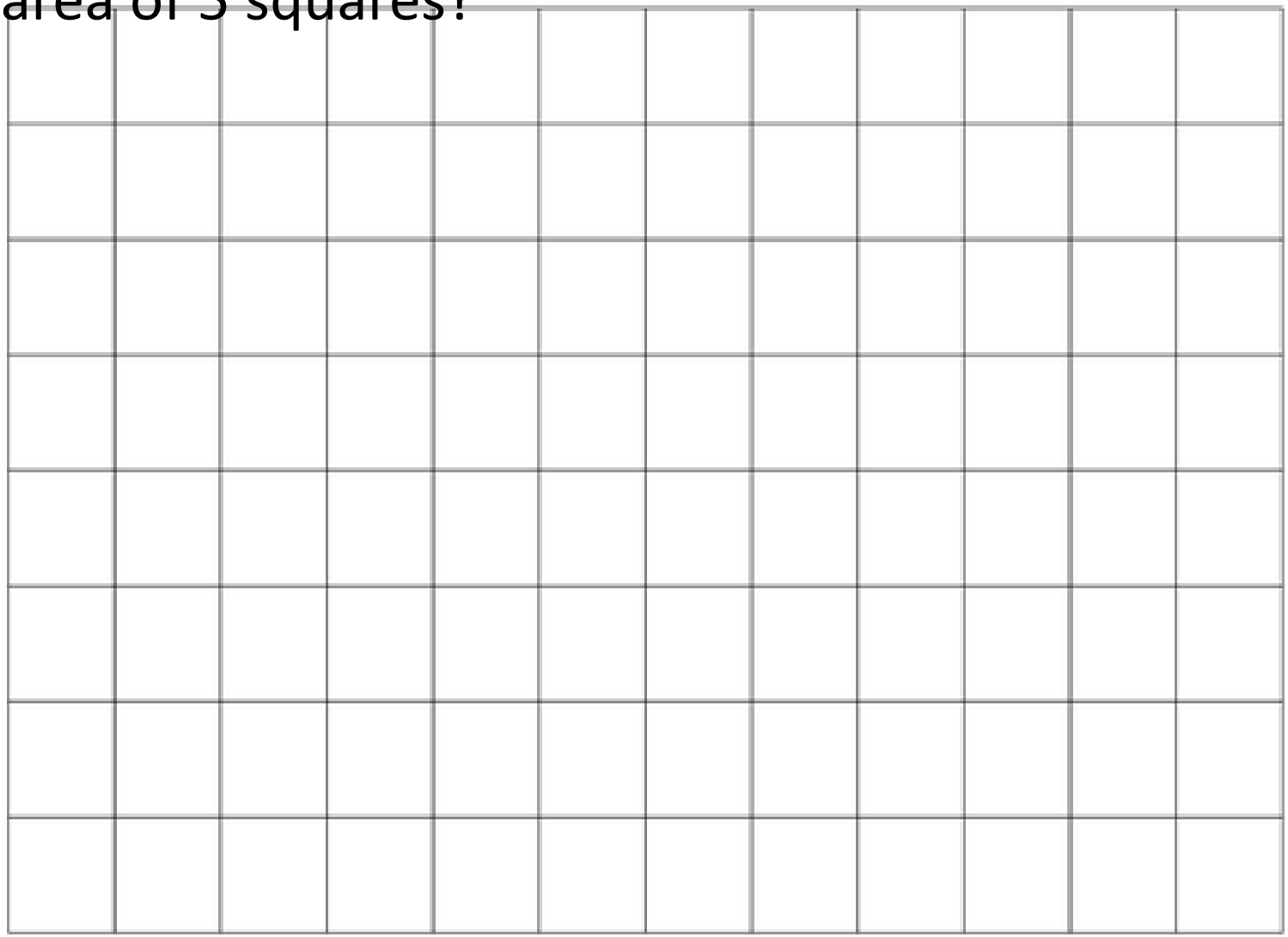

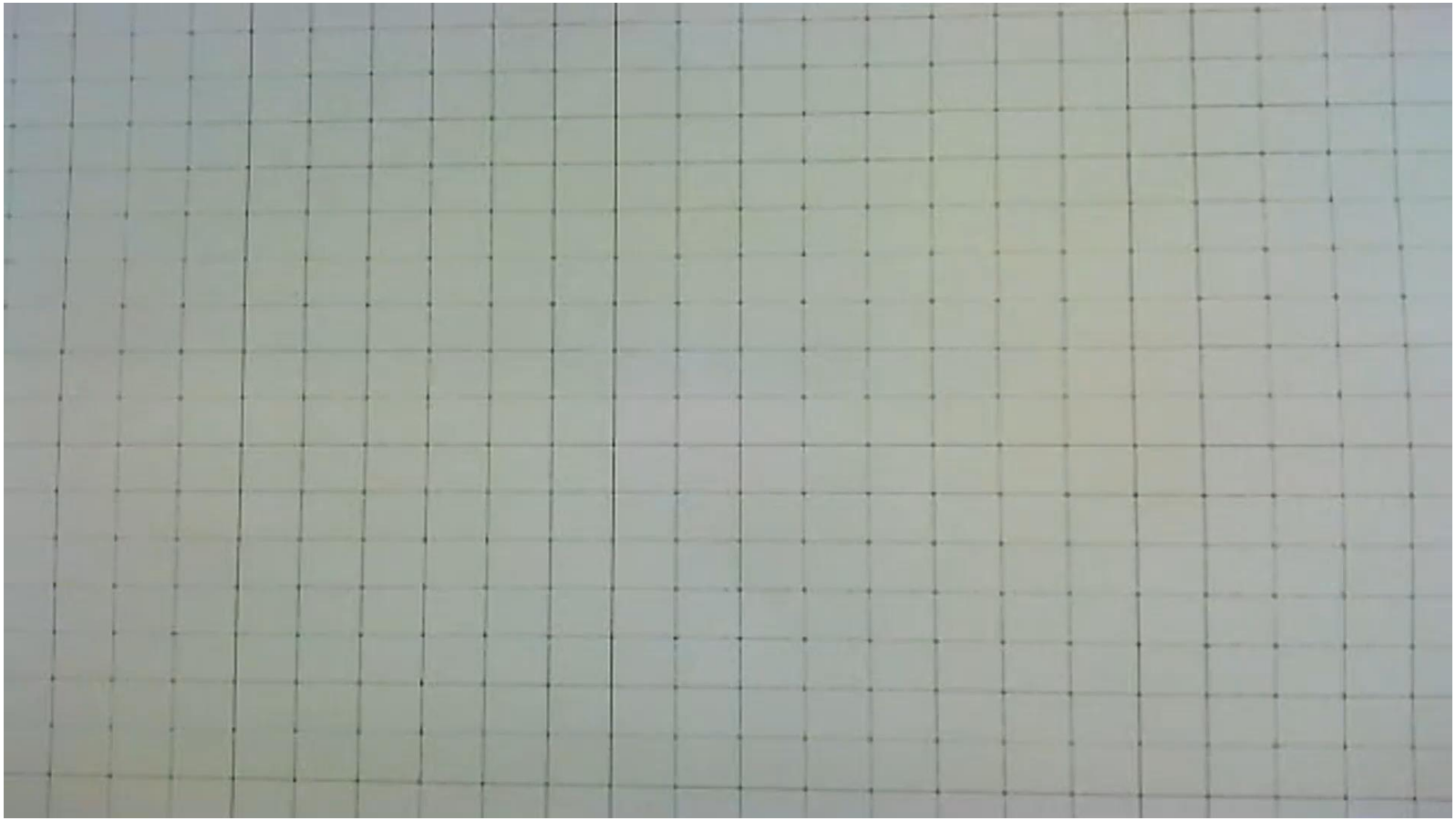

How many different shapes can you make with an area of 5 squares?

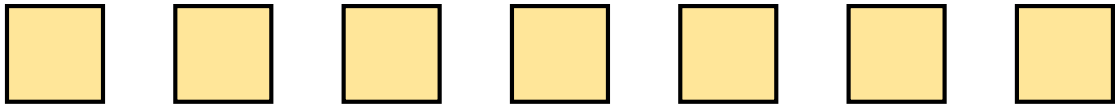

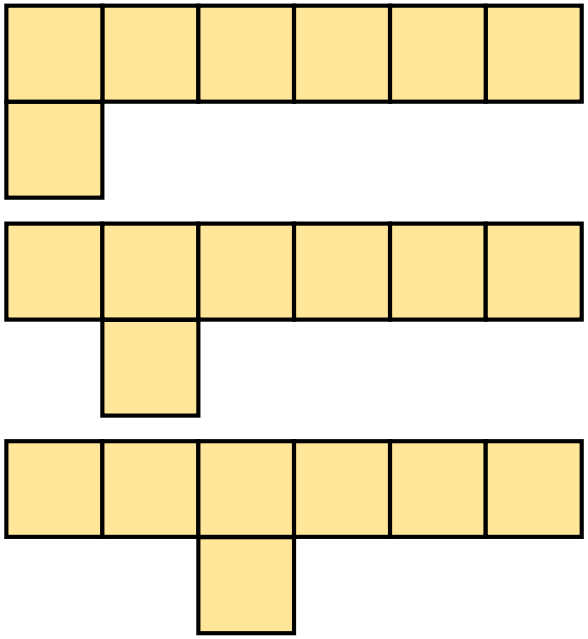

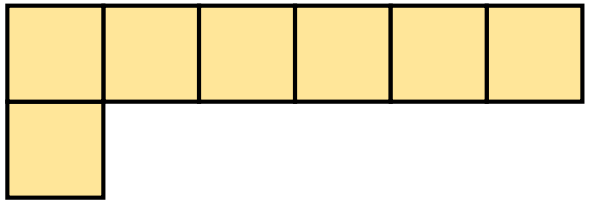

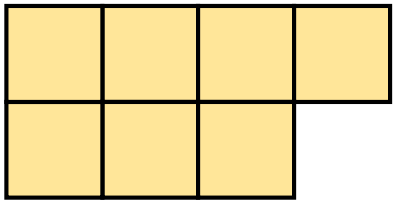

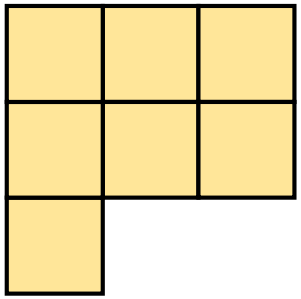

How many different rectilinear shapes can be made using seven squares?