Flashback 4

Monday 22nd February 2021

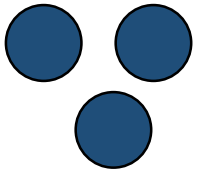

1)

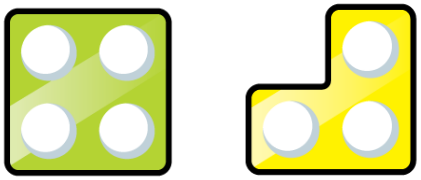

Work out 4 + 3

2)

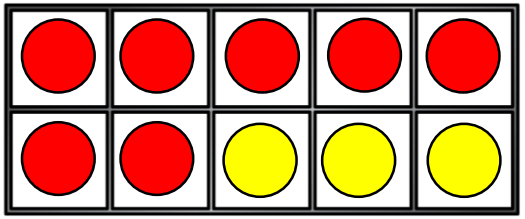

What is 7 + 3?

3) What is one more than 12?

4)

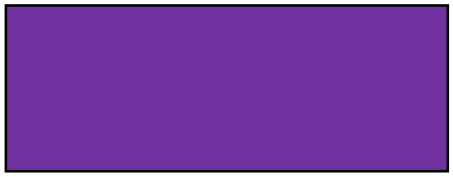

Name the shape.

White Rose Maths

Flashback 4

Tuesday 23rd February 2021

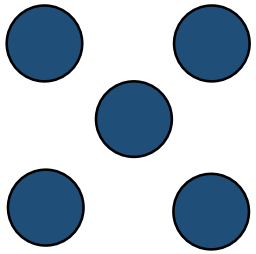

1)

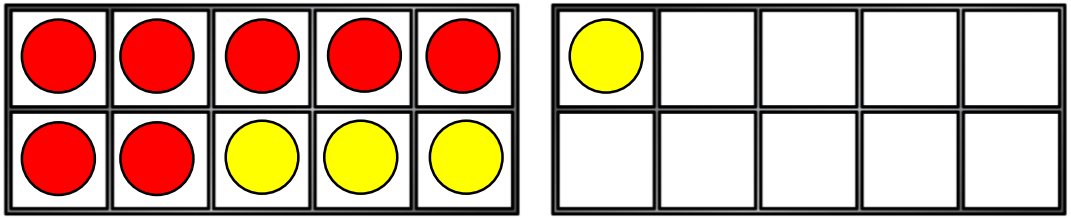

Work out 7 + 4

2) What is 6 + 4?

3) Write the number **seventeen** in numerals.

4)

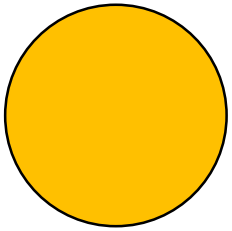

Name the shape.

White Rose Maths

Flashback 4

Wednesday 24th February 2021

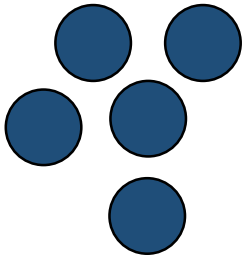

1)

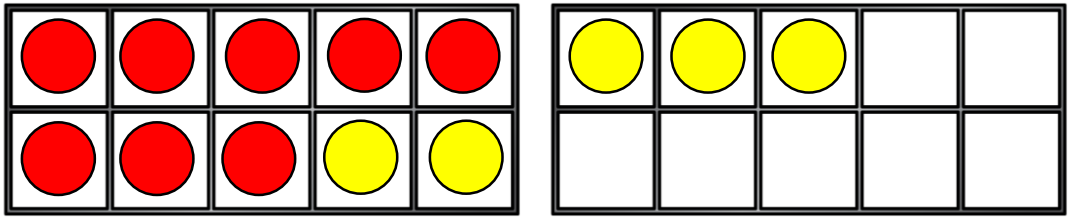

Add 5 and 8 together.

2) What is 5 + 5?

3) Write the number **eleven** in numerals.

4)

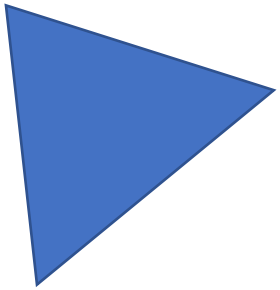

Name the shape.

White Rose Maths

Flashback 4

Thursday 25th February 2021

1)

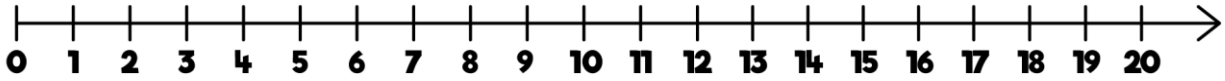

Calculate 9 + 4

2) What is one more than 7?

3) Complete the sentence using **less** or **more**.

7 is _____ than 15

4)

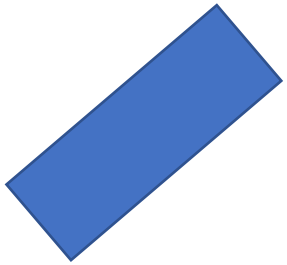

Name the shape.

White Rose Maths

Flashback 4

Friday 26th February 2021

1)

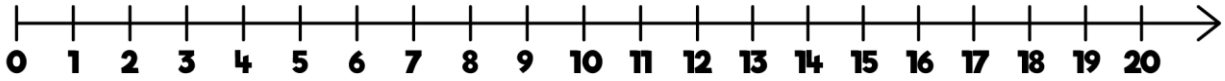

Calculate 8 + 6

2) What is one more than 15?

3) Complete the sentence using **less** or **more**.

12 is_____ than 3

4)

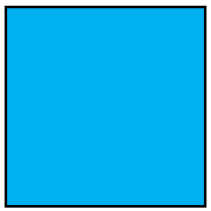

Name the shape.

White Rose Maths