**1**

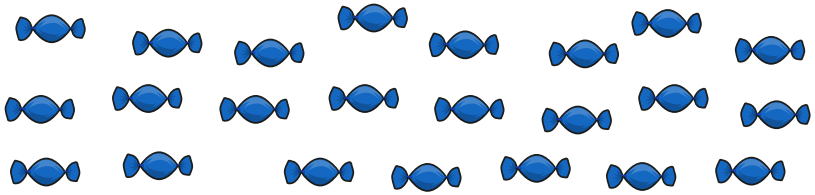

**a)** How many sweets are there?

**b)**

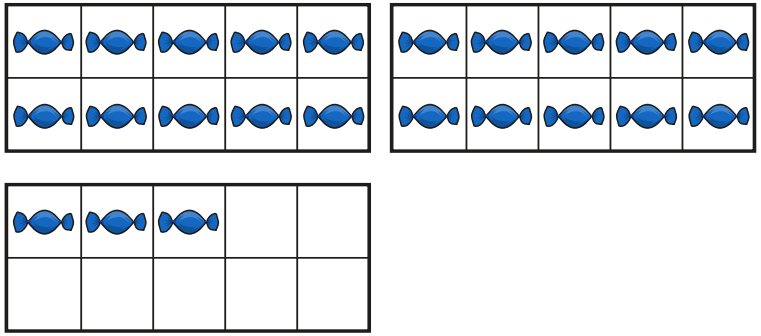

How many sweets are there?

**c)** Which were easier to count? Why?

**2**

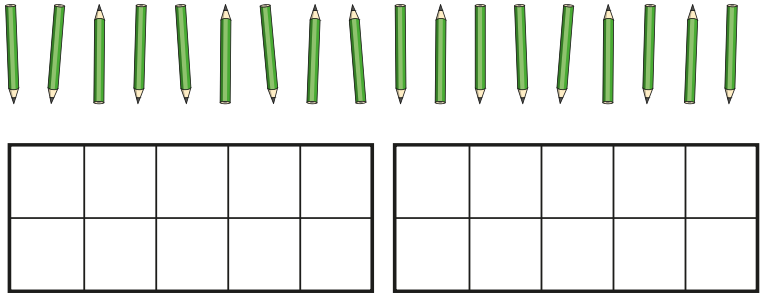

**a)** Draw counters to show how many pencils there are.

**b)** Complete the sentence.

There are ☐ pencils.

**c)** How do you know you have counted them all?

**3**

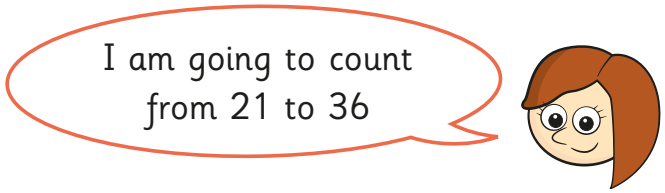


Will Rosie say the number 29?

How do you know?

© White Rose Maths 2019