Flashback 4

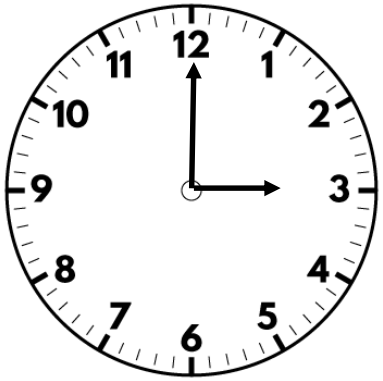

1) Work out $\frac{1}{5} + \frac{1}{10} + \frac{1}{20}$

2) Work out $\frac{7}{9} - \frac{2}{9}$

3) Write $\frac{18}{5}$ as a mixed number.

4) What is $634 \div 1$?

White Rose Maths

Flashback 4

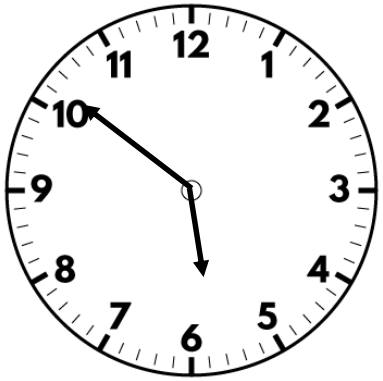

1) Work out $\frac{7}{30} + \frac{2}{15} + \frac{1}{3}$

2) What is $\frac{3}{10}$ less than $\frac{9}{10}$?

3) Change $7\frac{3}{10}$ to an improper fraction.

4) What is the value of the 2 in the number 6,328?

White Rose Maths

Flashback 4

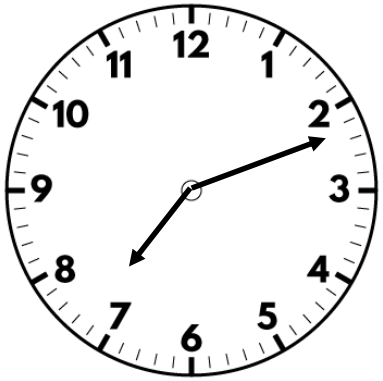

1) Add $\frac{3}{4}$ to $\frac{5}{8}$

2) Work out $\frac{17}{20} - \frac{7}{20}$

3) Fill in the missing number. $\frac{12}{16} = \frac{\square}{4}$

4) What is 273×0 ?

White Rose Maths

Flashback 4

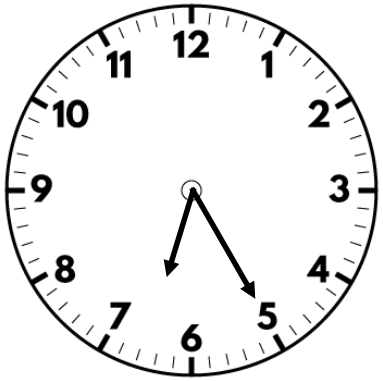

1) Work out $\frac{3}{5} + \frac{7}{20} + \frac{1}{10}$

2) Add $\frac{1}{5}$ and $\frac{1}{10}$

3) Write $\frac{29}{6}$ as a mixed number.

4) Add together 724 and 879

White Rose Maths

Flashback 4

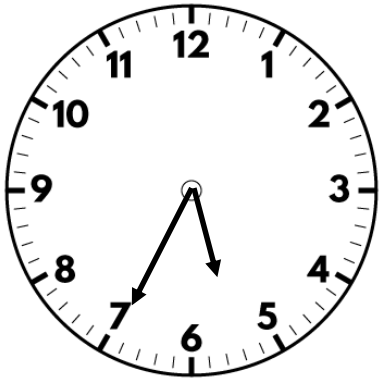

1) Work out $3\frac{1}{2} + 2\frac{1}{4}$

2) Add $\frac{3}{7}$ and $\frac{5}{14}$

3) Change $5\frac{3}{7}$ to an improper fraction.

4) What number is 600 less than 4,371?

White Rose Maths